Practice Test

ORExt

Grade 5

Science

Scoring Protocol
and
Student Materials

Oregon Department of Education
Behavioral Research and Teaching - UO

Oregon Extended Assessment Practice Test

Test Administration Instructions

This test form contains all materials you will need to administer the ORExt practice test, including the Scoring Protocol (SP) and Student Materials (SM).

- SP – includes administration directions, item prompts, and scoring information that the Qualified Assessor (QA) needs to administer the ORExt.
- SM – includes item prompts and answer choices for the student to review and select answers.
- In the SP all items are identified as Low (L), Medium (M), or High (H) difficulty at the beginning of the item prompt. Most Low level items have iconic answer choices to support student access. QAs may substitute objects or picture-symbols that the student is more familiar with for all Low level items.
- All instructions for the QA are written in parentheticals in the SP, e.g., (Point to student materials.). All prompts are written in plain text.
- The prompt is also written in the SM for the student to review. The SM contains three answer choices. Students can respond to prompts in their preferred communication modality (e.g., speech, sign, pointing, eye gaze, etc.).
- Follow all instructions provided in the SP. The majority of items can be read aloud entirely, including answer choices. When read aloud is not acceptable (only in ELA decoding items), the SP will explicitly state that the QA should NOT read the answer choices for that item.
- Provide the student the level of support that they need to access each test item (i.e., Full Physical, Partial Physical, Visual/Verbal/Gestural, or Full Independence), while not violating the item construct.
- Read directions carefully and deliberately to the student.
- Start with the directive statement to focus student attention on the SM.
- Read the item prompt (question) first (unless the student consistently needs the directive statement read to them).
- Move on to the next item if the student responds/selects an answer choice.
- Re-read the directive statement for the item if the student does not respond and then repeat the prompt. Re-read as often as necessary all directions, prompts, and directive statements.
- Point to each answer choice as it is read.
- Provide general praise of student effort, but do not lead the student to a correct answer.
- Move on to the next item after two attempts with no response and record a zero in the SP.
- Score all items as correct (=1) or incorrect (=0).

Item 1

L - This tower is made of blocks. (Point to student materials.) Which is the same as one of the blocks: circle, triangle, or cube?

Scoring: 0 = incorrect; 1 = correct

Option:	*A*	*B*	*C*	*Correct*	*Student Response*
	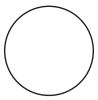 circle	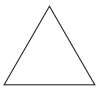 triangle	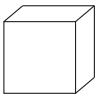 cube	c	

Item 2

L - Here is a basketball. (Point to basketball.) What shape is this basketball: circle, square, or triangle?

Scoring: 0 = incorrect; 1 = correct

Option:	*A*	*B*	*C*	*Correct*	*Student Response*
	circle	square	triangle	a	

Item 3

L - Here is a whale. (Point to prompt.) Where do whales live: mountain, desert, or ocean?

Scoring: 0 = incorrect; 1 = correct

Option:	*A*	*B*	*C*	*Correct*	*Student Response*
	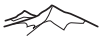 mountain	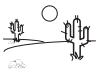 desert	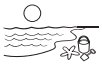 ocean	c	

Item 4

L - Here are three living things. (Point to answer choices.) Which is an animal: horse, mushroom, or tree?

Scoring: 0 = incorrect; 1 = correct

Option:	*A*	*B*	*C*	*Correct*	*Student Response*
	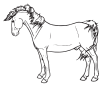 horse	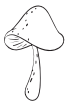 mushroom	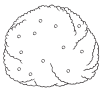 tree	a	

Item 5

M - Here is a bird. (Point to student materials.) If a bird drops a worm, which direction will gravity force it: up, sideways, or down?

Scoring: 0 = incorrect; 1 = correct

Option:	*A*	*B*	*C*	*Correct*	*Student Response*
	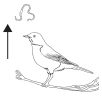 up	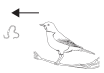 sideways	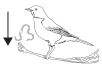 down	c	

Item 6

M - This is a dog. (Point to prompt.) Which keeps the dog warm: rain, Sun, or Moon?

Scoring: 0 = incorrect; 1 = correct

Option:	*A*	*B*	*C*	*Correct*	*Student Response*
	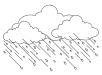 rain	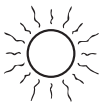 Sun	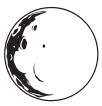 Moon	b	

Item 7

M - This is a mouse. (Point to mouse.) Which does a mouse need to survive: rocks, water, or candy?

Scoring: 0 = incorrect; 1 = correct

Option:	*A*	*B*	*C*	*Correct*	*Student Response*
	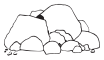 rocks	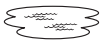 water	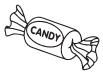 candy	b	

Item 8

M - This tomato plant is wilting. (Point to prompt.) Which would help the tomato plant: watering, swimming, or reading?

Scoring: 0 = incorrect; 1 = correct

Option:	*A*	*B*	*C*	*Correct*	*Student Response*
	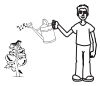 watering	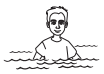 swimming	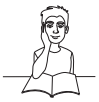 reading	a	

Item 9

H - Here is the Earth, Sun, and a star. (Point to each as you read them.) Why does the Sun seem brighter than this star on Earth: is it bigger, smaller, or closer?

Scoring: 0 = incorrect; 1 = correct

Option:	*A*	*B*	*C*	*Correct*	*Student Response*
	bigger	smaller	closer	c	

Item 10

H - Here are three objects. (Point to answer choices.) Which gives off light to make a shadow: flashlight, calculator, or pen?

Scoring: 0 = incorrect; 1 = correct

Option:	*A*	*B*	*C*	*Correct*	*Student Response*
	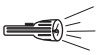 flashlight	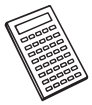 calculator	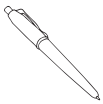 pen	a	

Item 11

H - Here are three things. (Point to answer choices.) Which has the most water: ocean, cloud, or lake?

Scoring: 0 = incorrect; 1 = correct

Option:	*A*	*B*	*C*	*Correct*	*Student Response*
	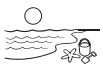 ocean	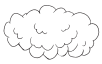 cloud	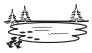 lake	a	

Item 12

H - Here are three pictures. (Point to answer choices.) Which pollutes the Earth: A, B, or C?

Scoring: 0 = incorrect; 1 = correct

Option:	*A*	*B*	*C*	*Correct*	*Student Response*
	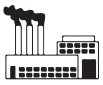 A	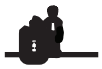 B	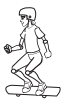 C	a	

Item 1

Which is the same as one of the blocks?

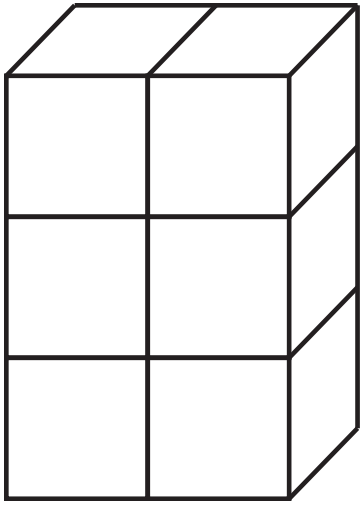

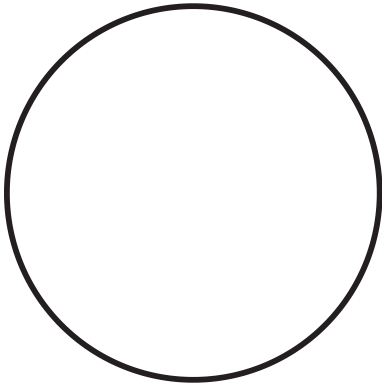

circle

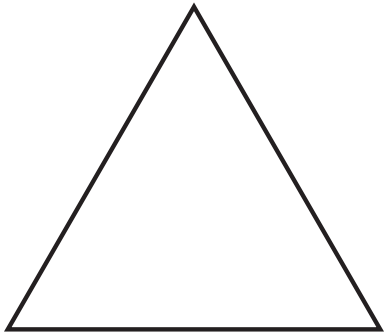

triangle

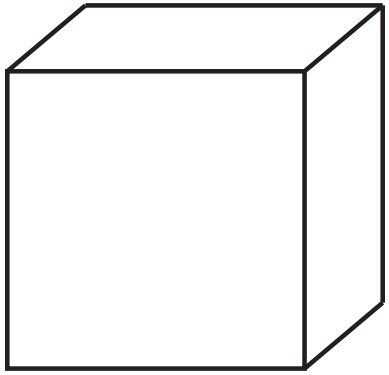

cube

Item 2

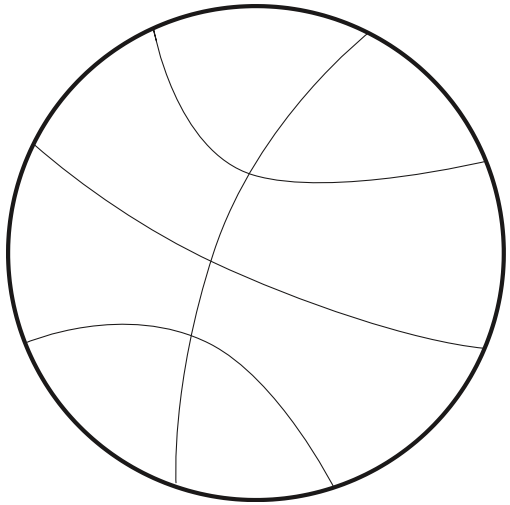

What shape is this basketball?

circle

square

triangle

Item 3

Where do whales live?

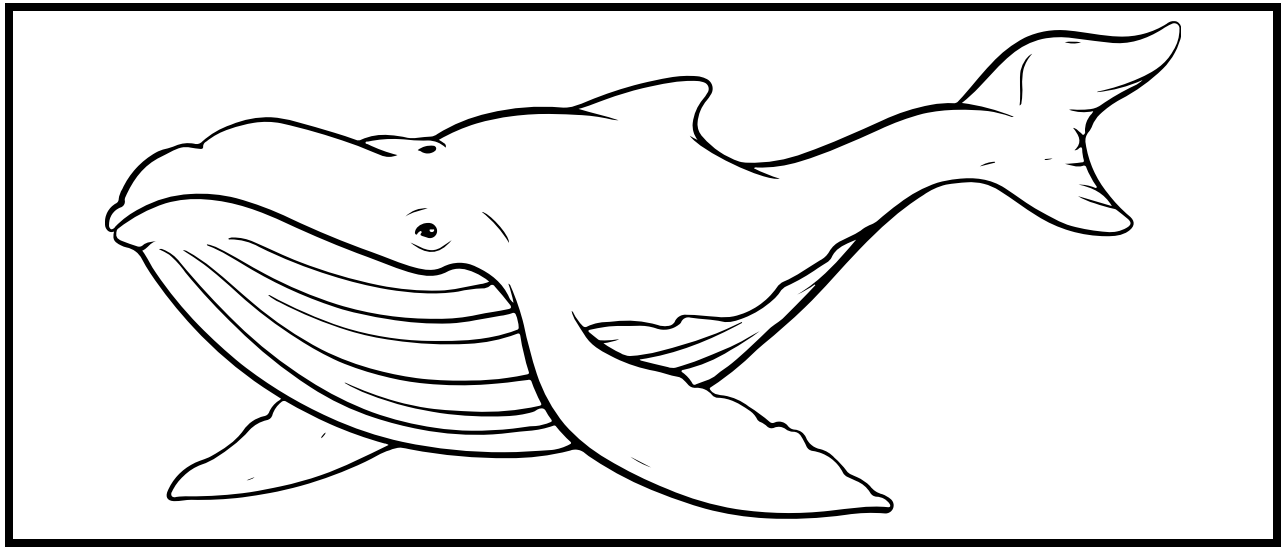

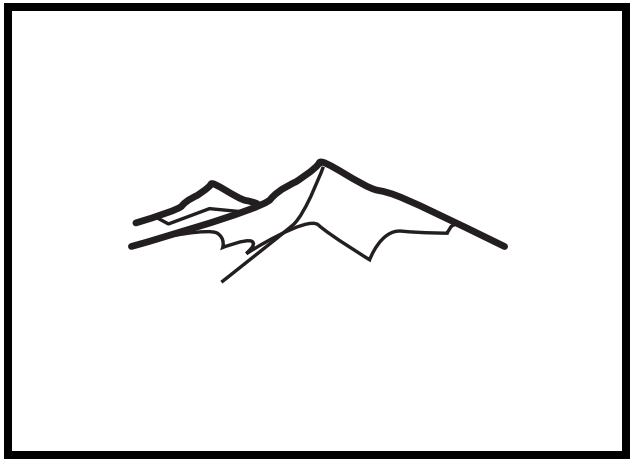

mountain

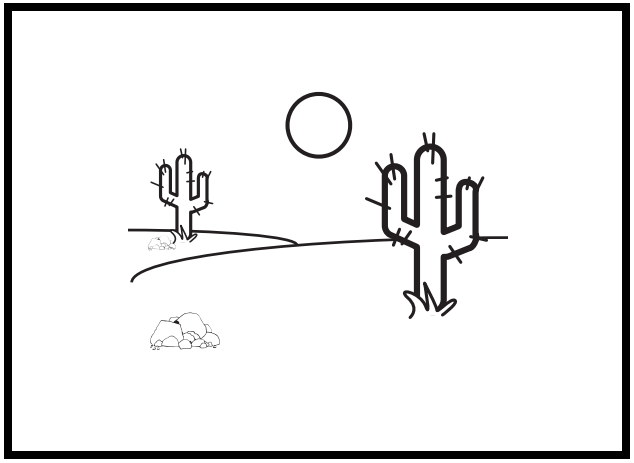

desert

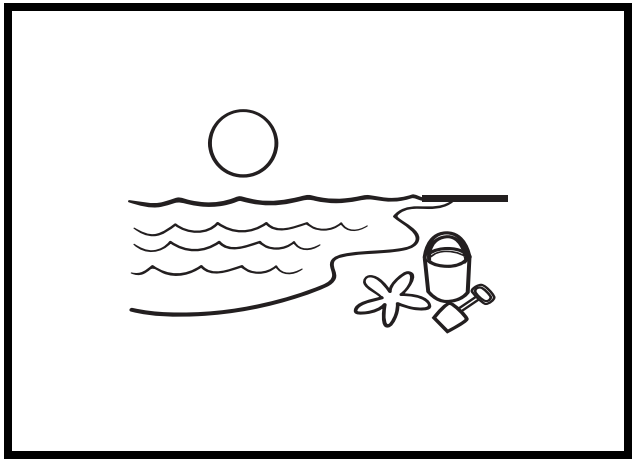

ocean

Item 4

Which is an animal?

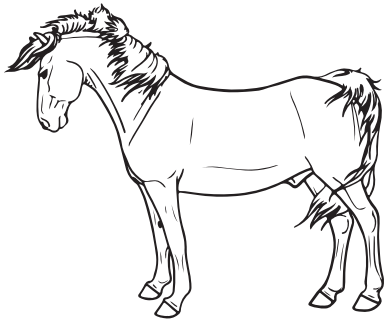

horse

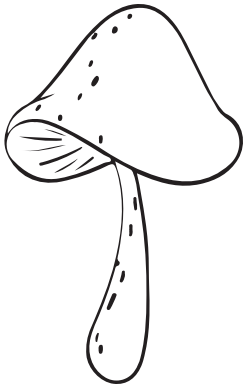

mushroom

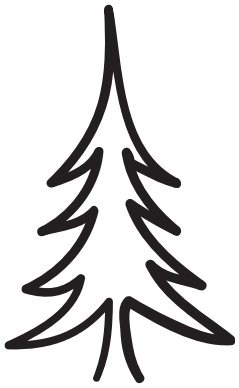

tree

Item 5

If a bird drops a worm, which direction will gravity force it?

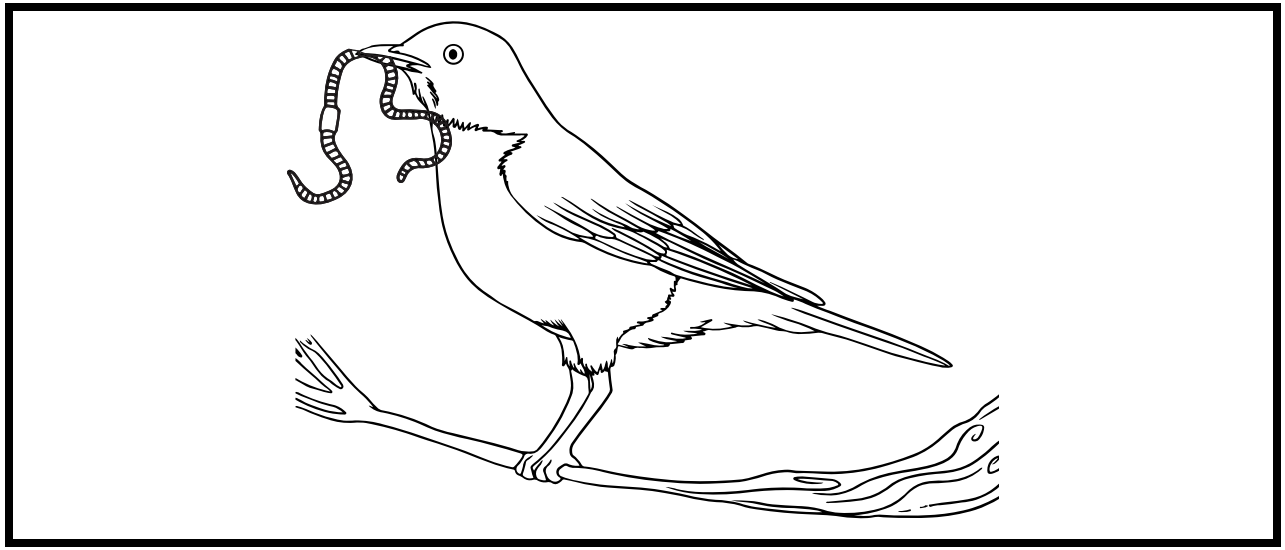

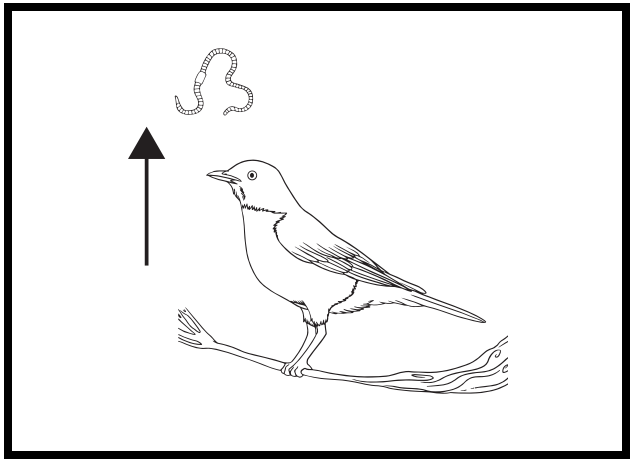

up

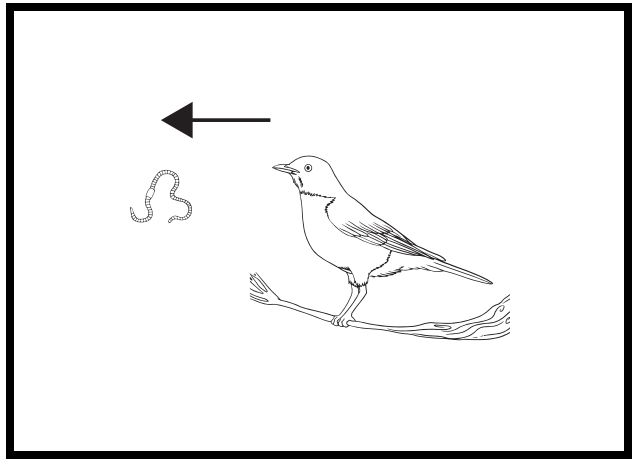

sideways

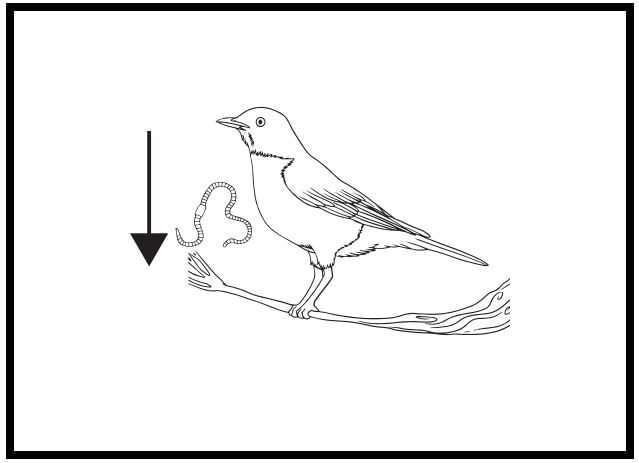

down

Item 6

Which keeps the dog warm?

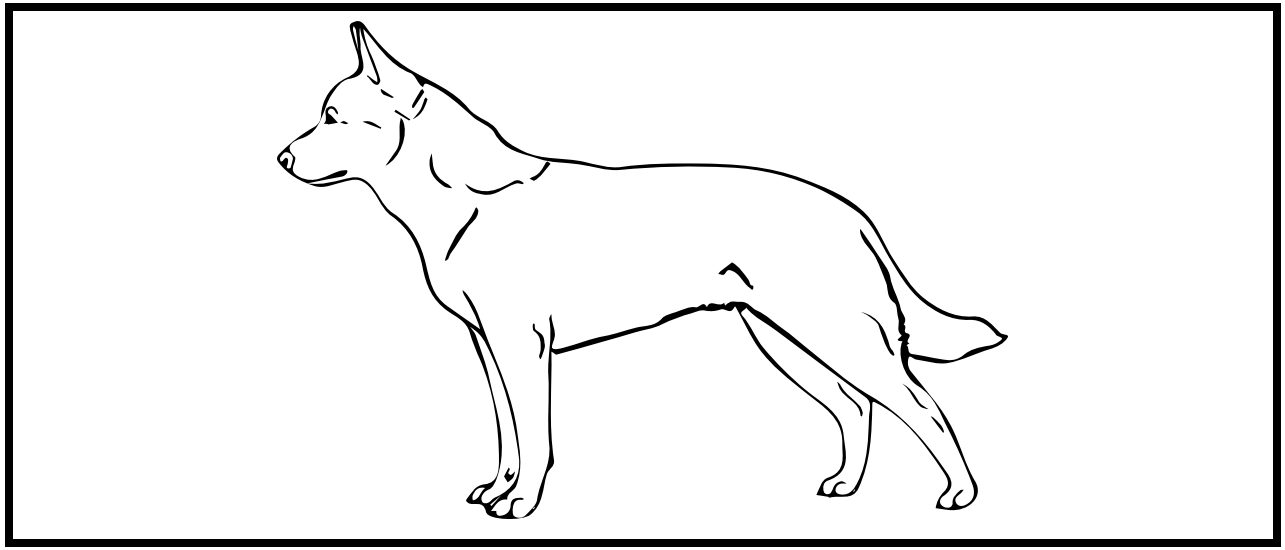

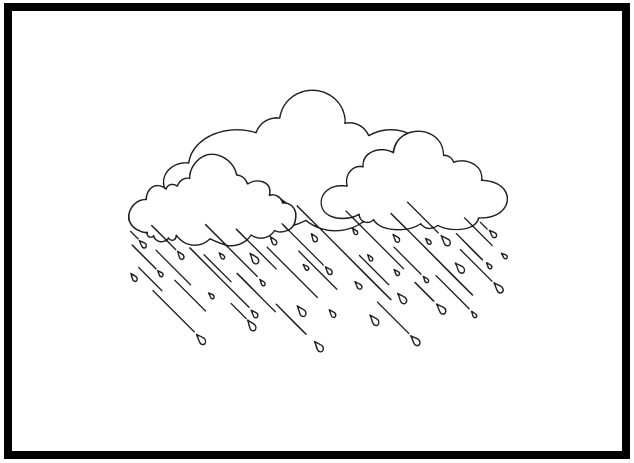

rain

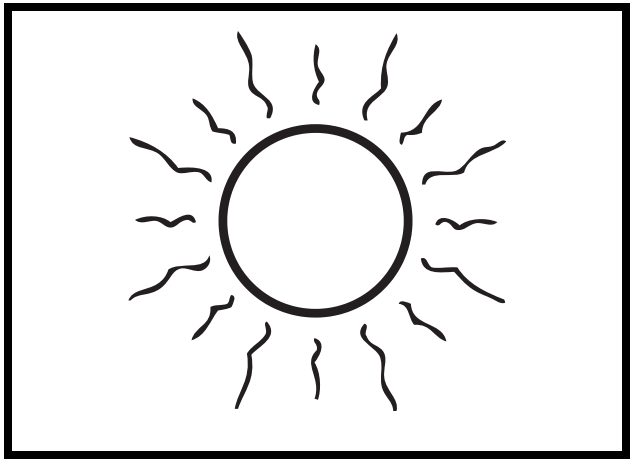

Sun

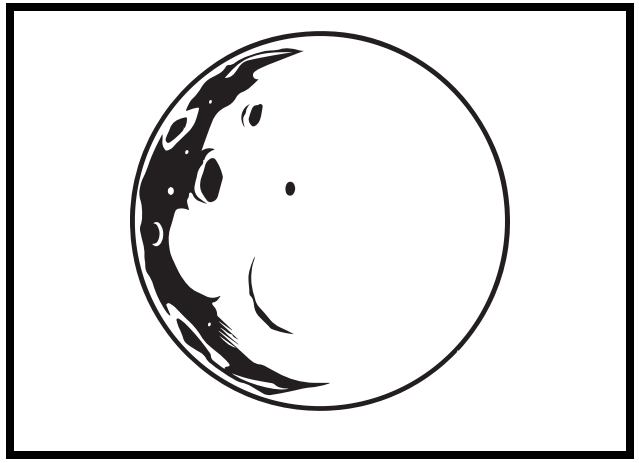

Moon

Item 7

Which does a mouse need to survive?

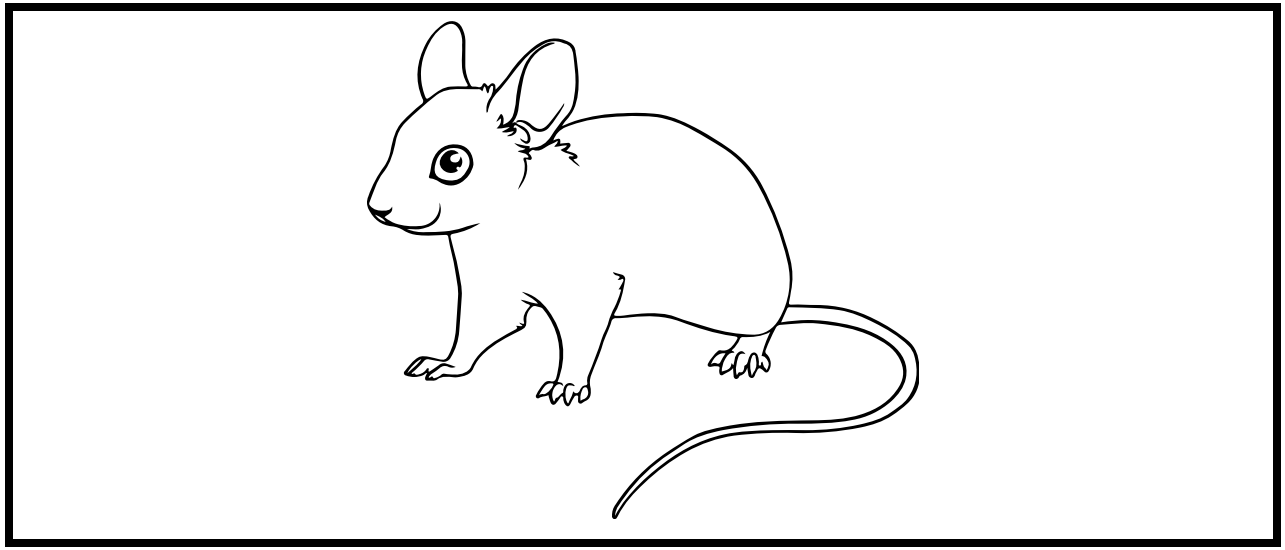

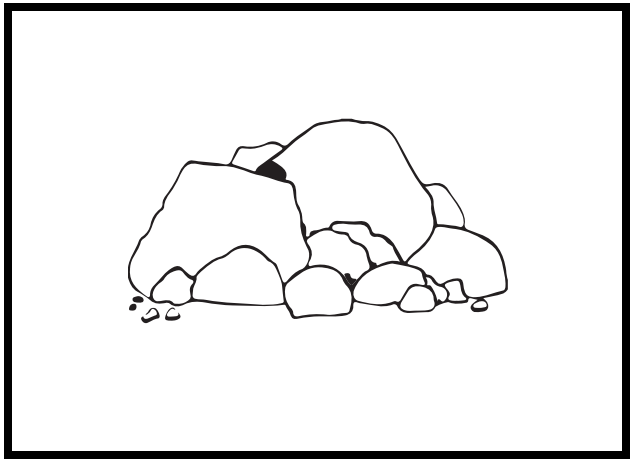

rocks

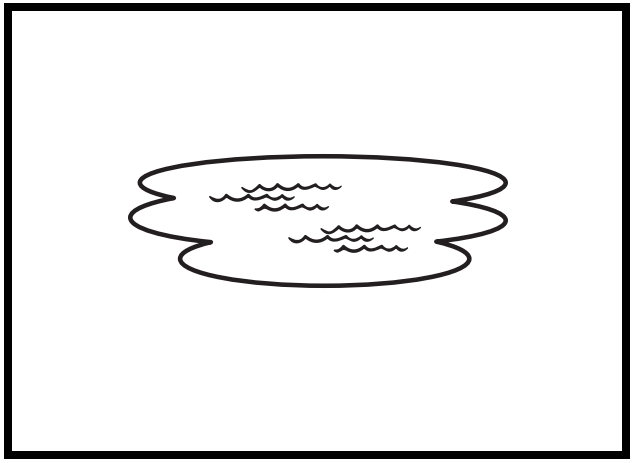

water

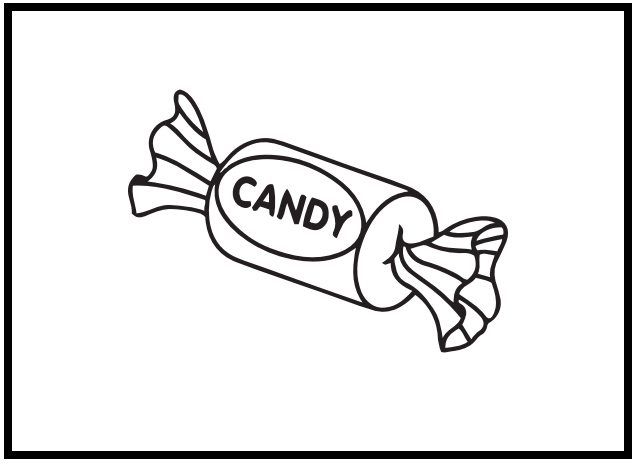

candy

Item 8

This tomato plant is wilting. Which would help the tomato plant?

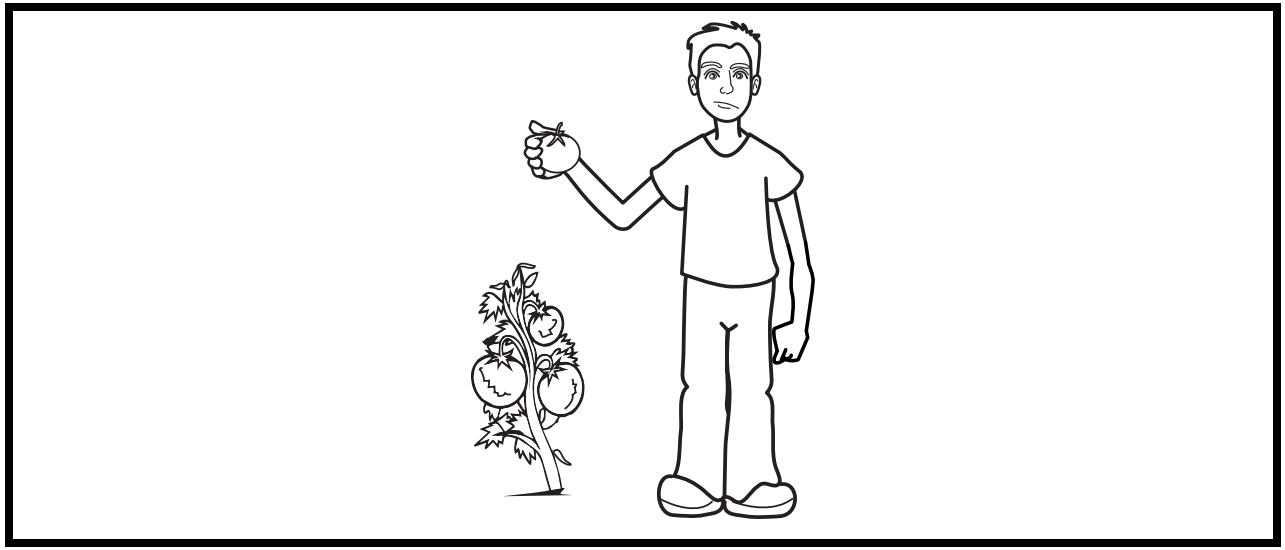

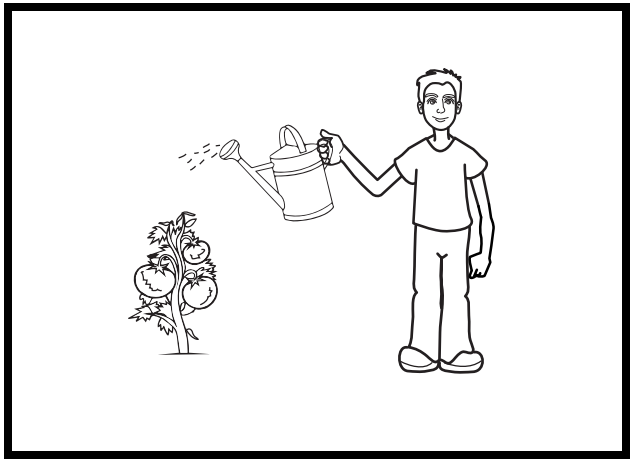

watering

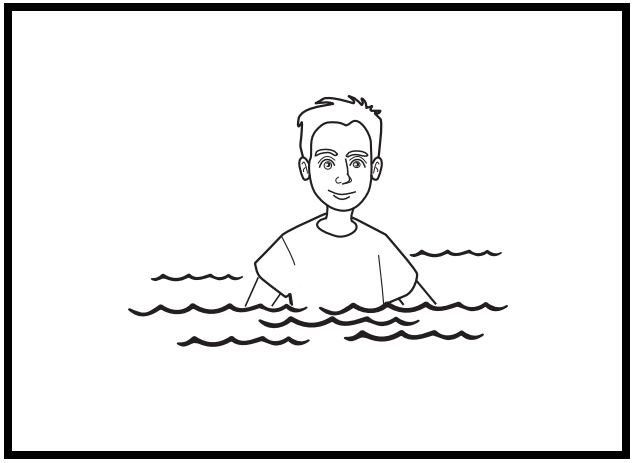

swimming

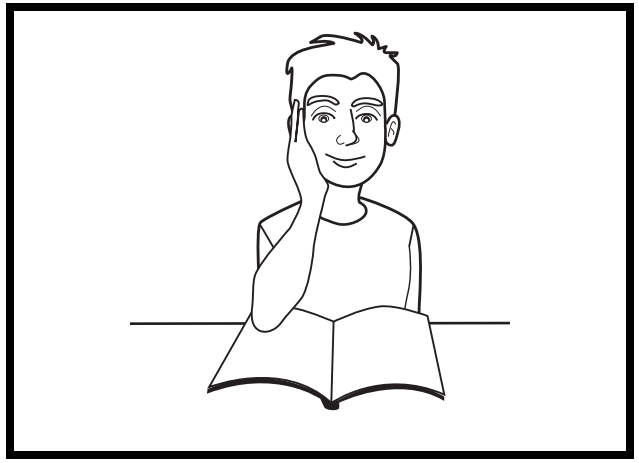

reading

Item 9

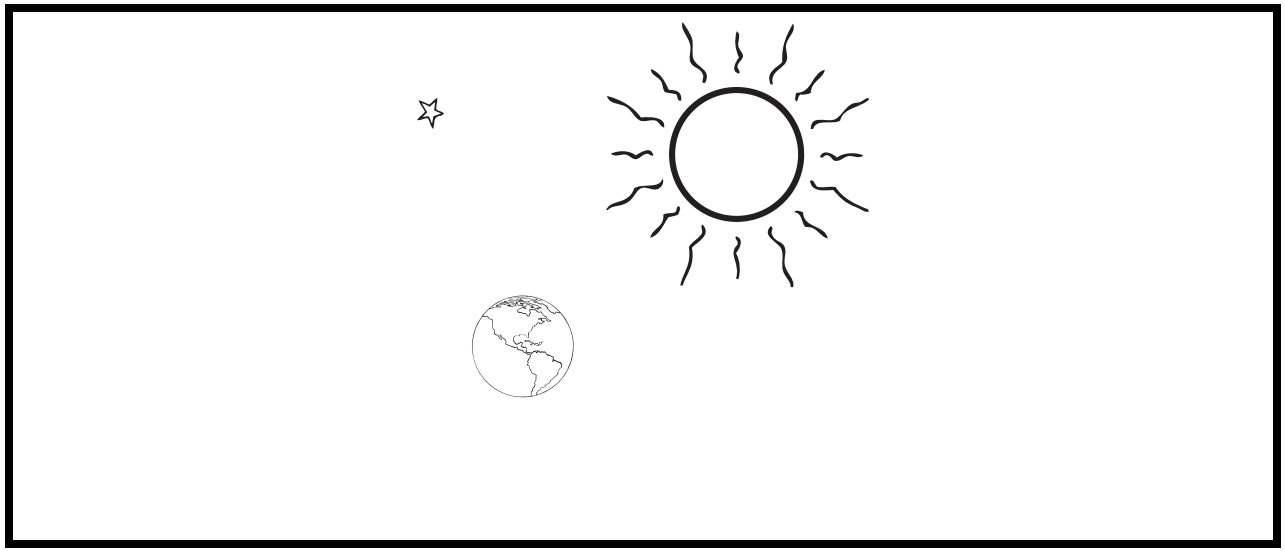

Why does the Sun seem brighter than this star on Earth?

bigger

smaller

closer

Item 10

Which gives off light to make a shadow?

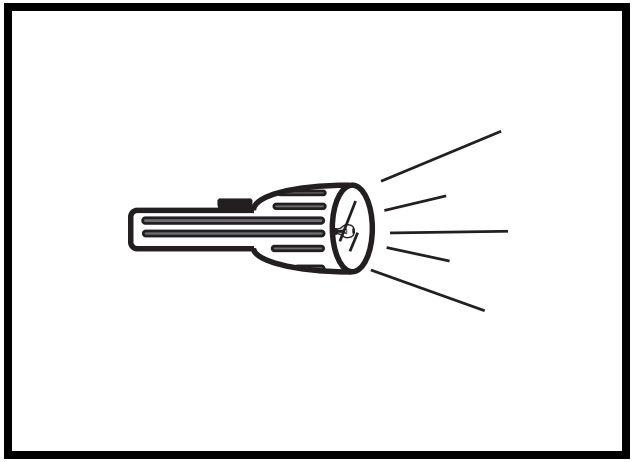

flashlight

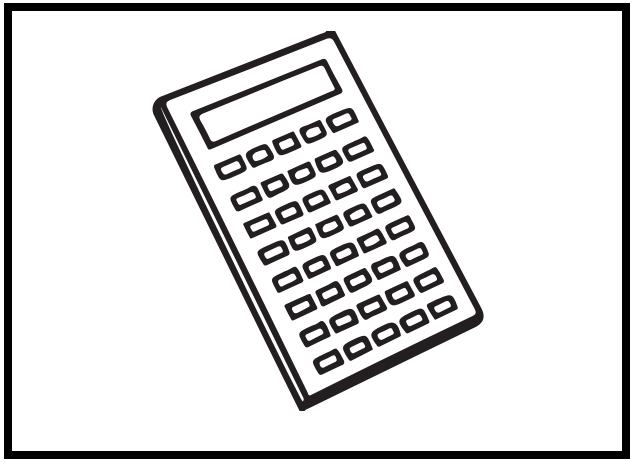

calculator

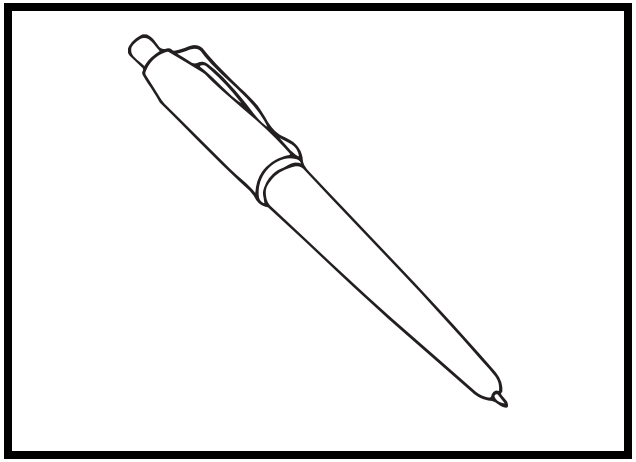

pen

Item 11

Which has the most water?

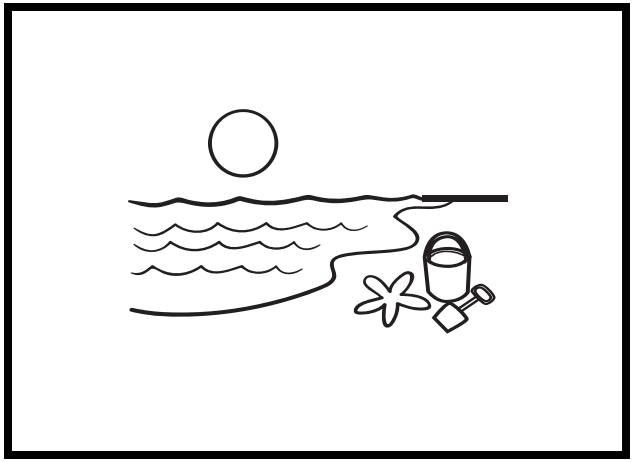

ocean

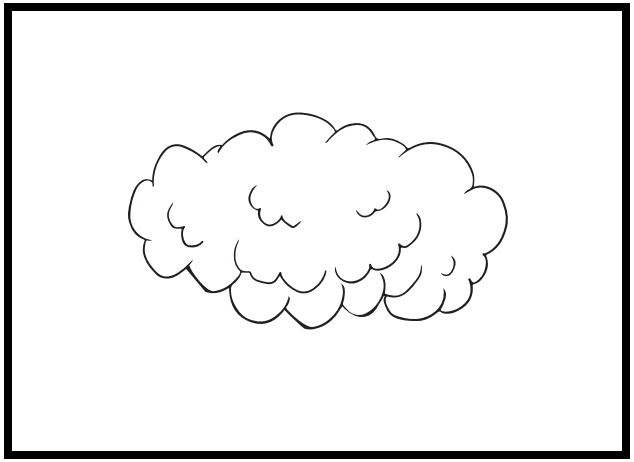

cloud

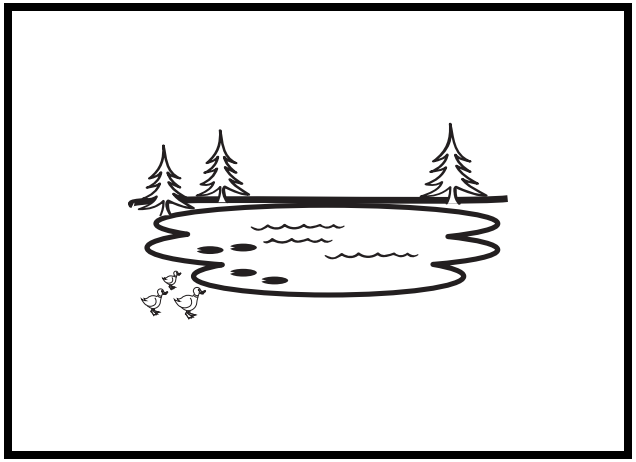

lake

Item 12

Which pollutes the Earth?

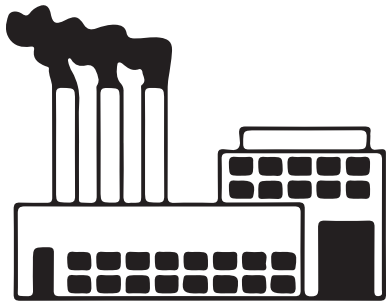

A

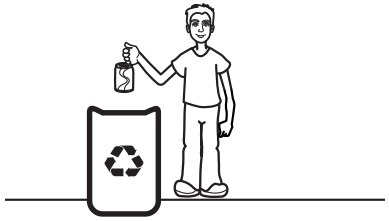

B

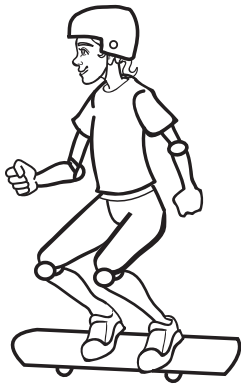

C